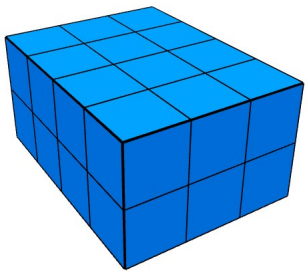

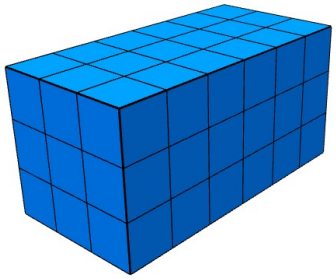

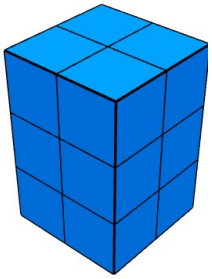

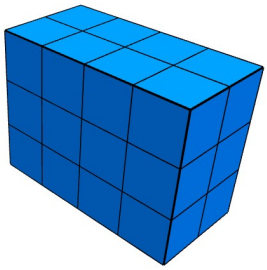

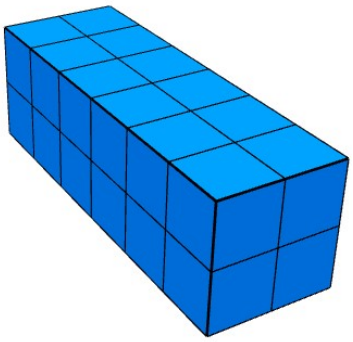

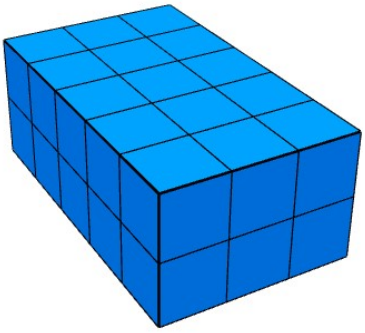

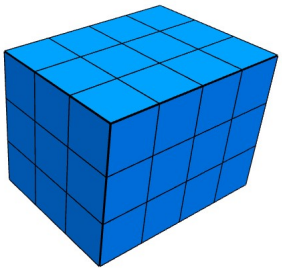

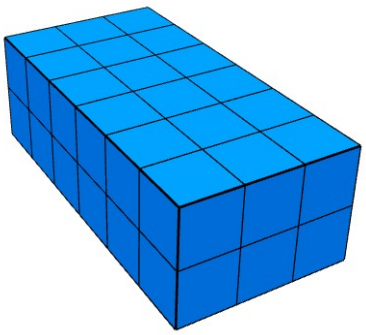

Hoeveel blokjes tel je?

Oplossing

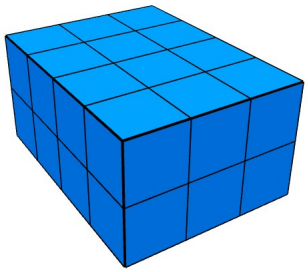

4 x 3 x 2 = **24**

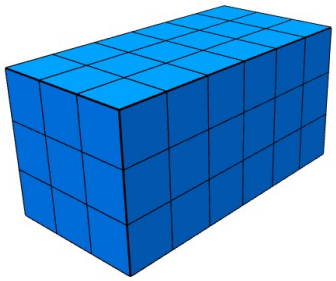

3 x 6 x 3 = **54**

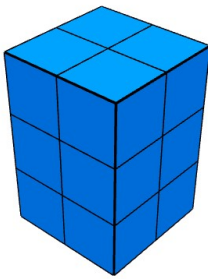

2 x 2 x 3 = **12**

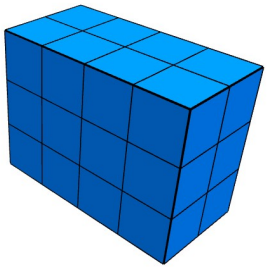

4 x 2 x 3 = **24**

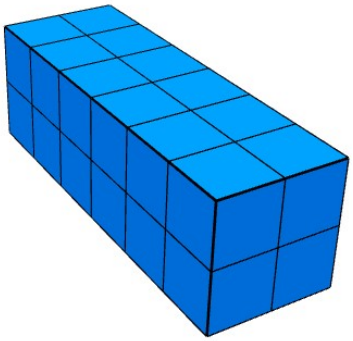

6 x 2 x 2 = **24**

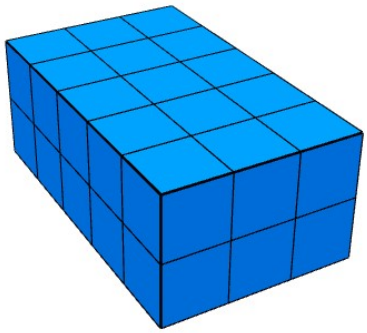

5 x 3 x 2 = **30**

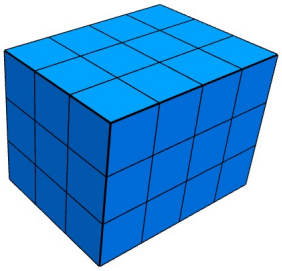

3 x 4 x 3 = **36**

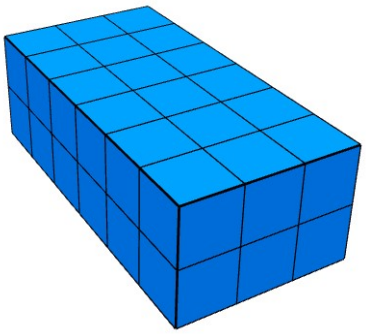

6 x 3 x 2 = **36**